Flashcards - Contando de 1 a 10

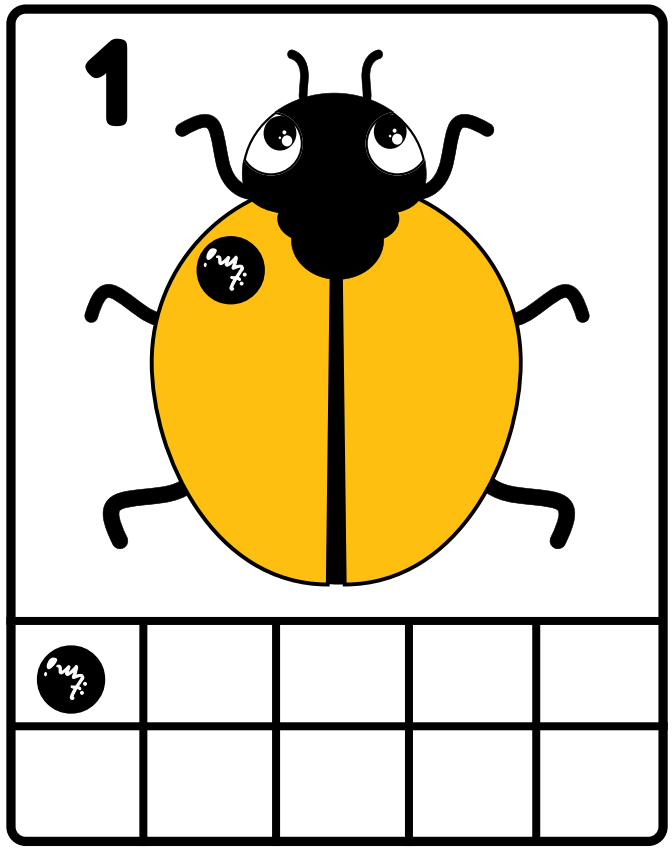

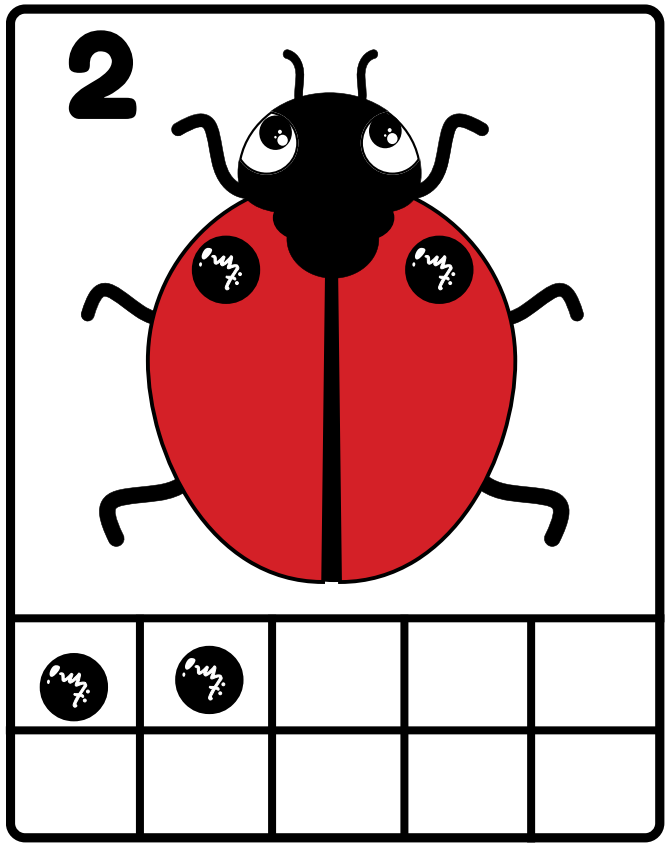

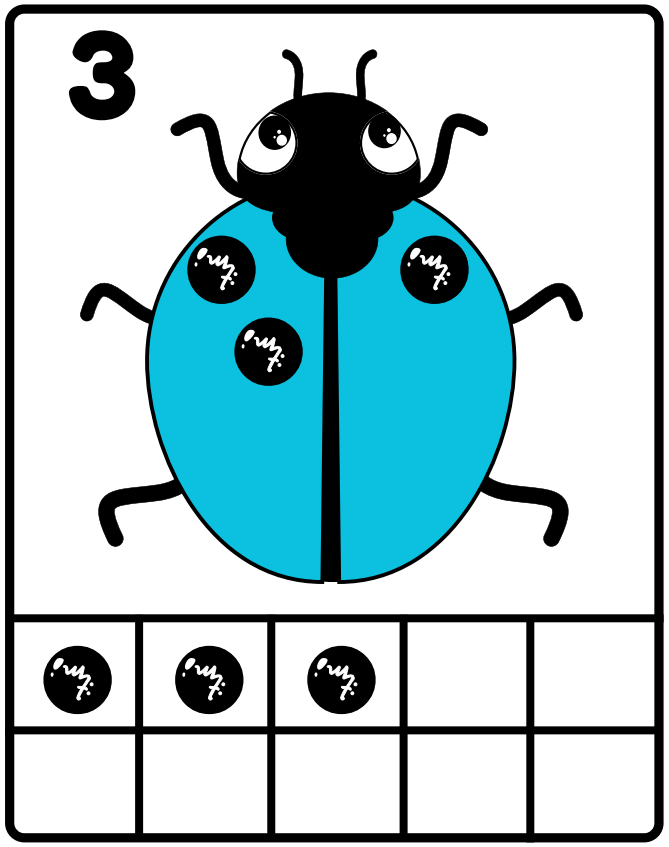

@matematicamonteiro

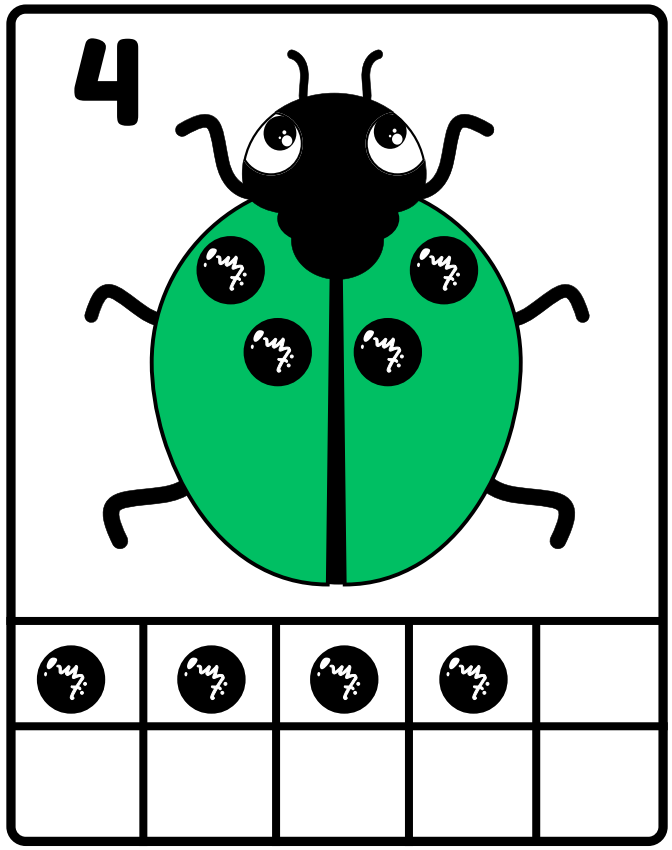

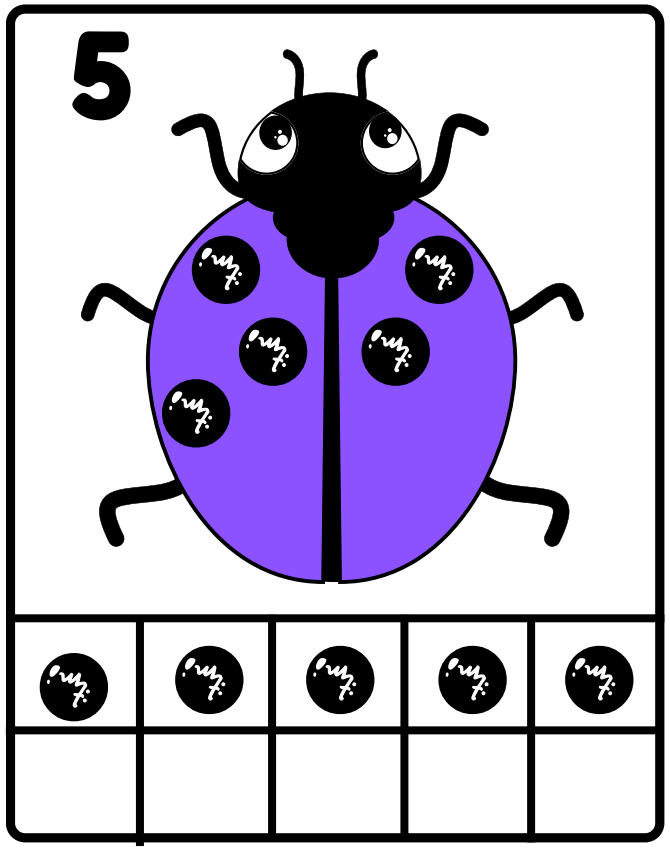

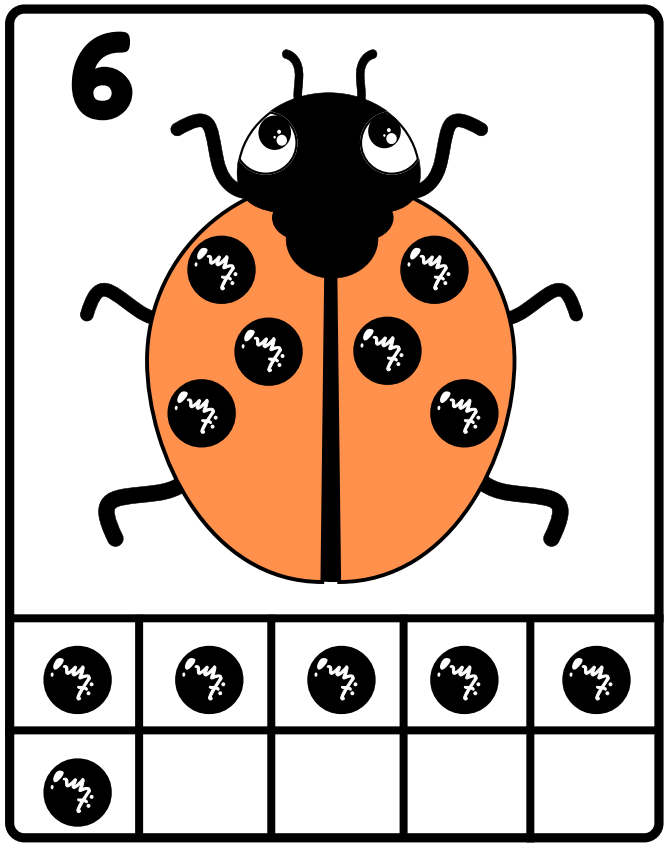

@matematicamonteiro

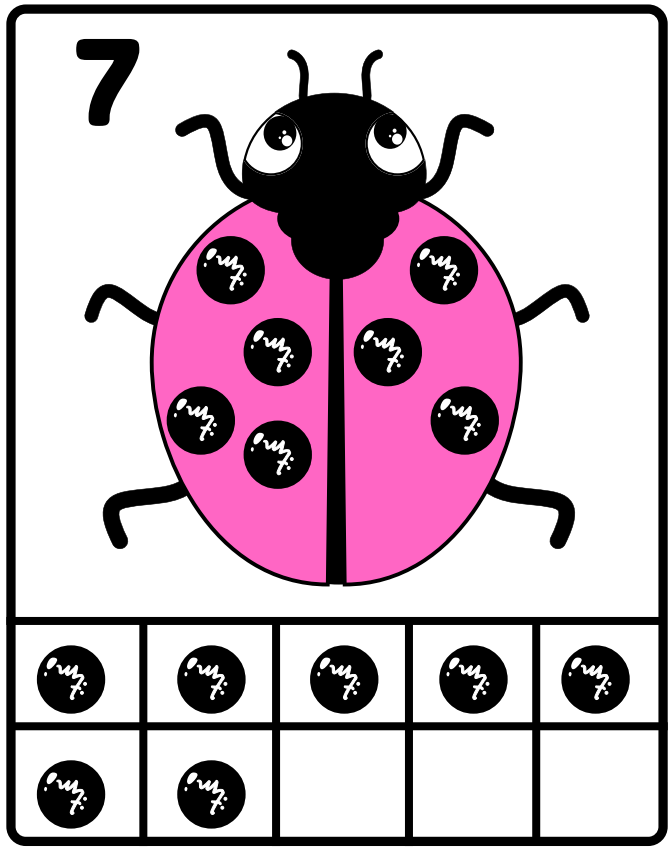

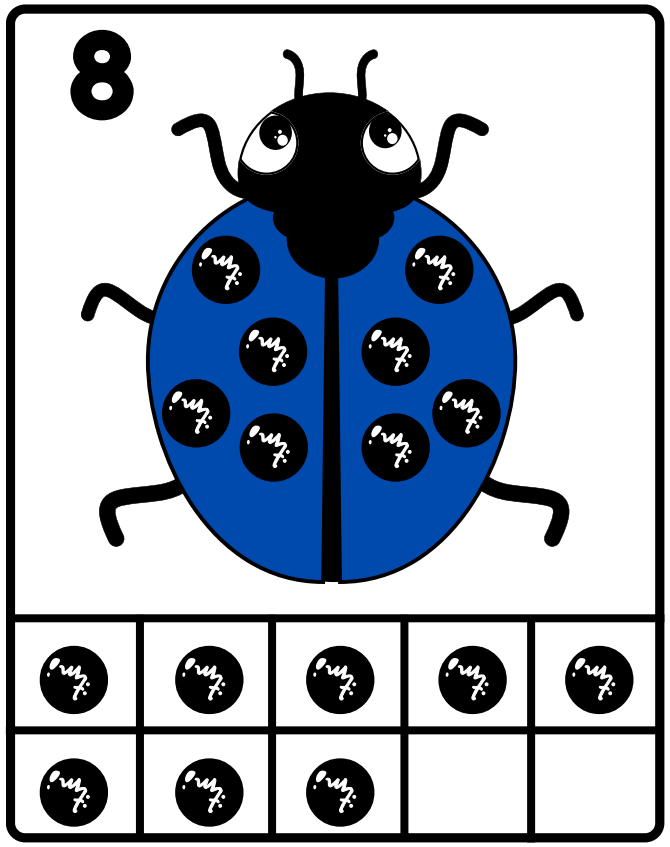

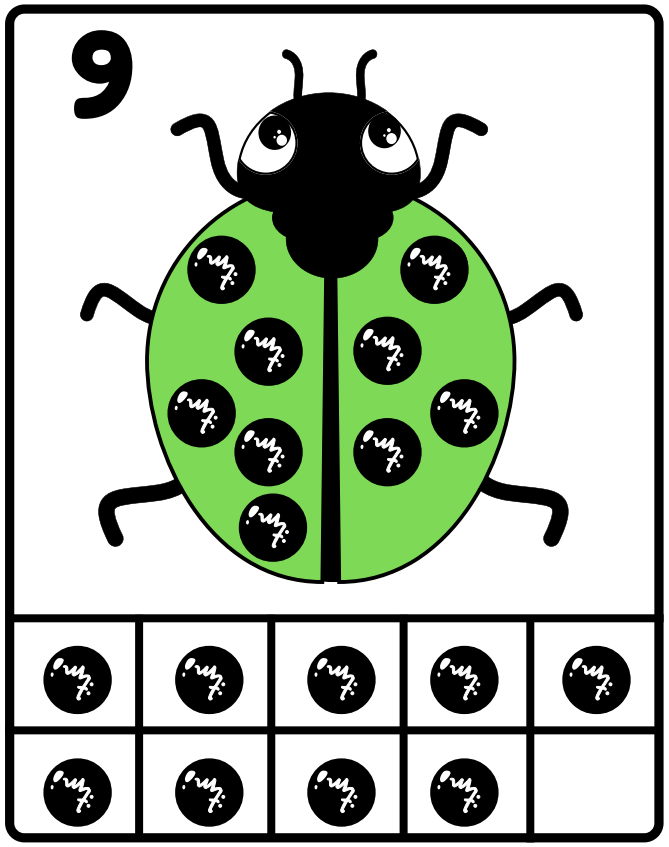

@matematicamonteiro

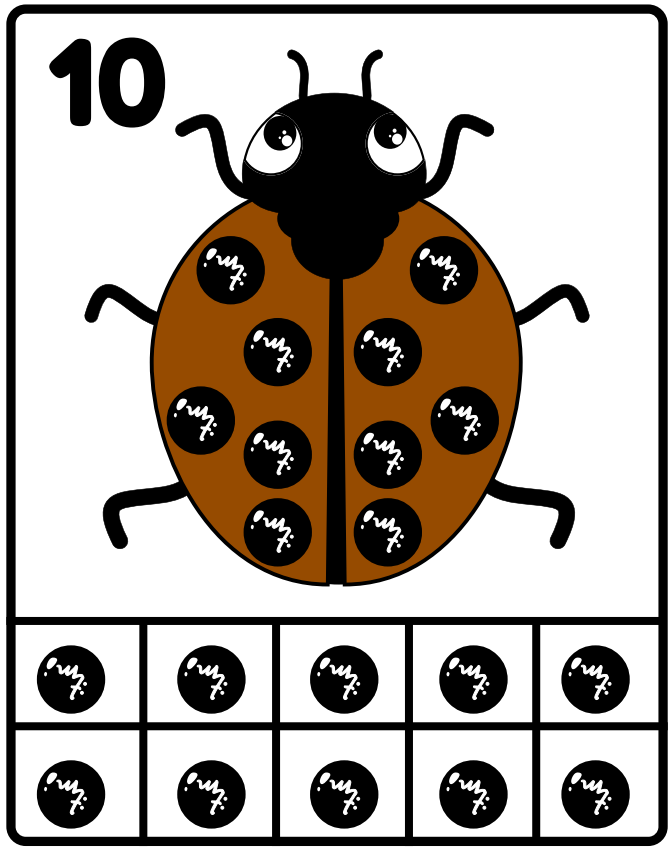

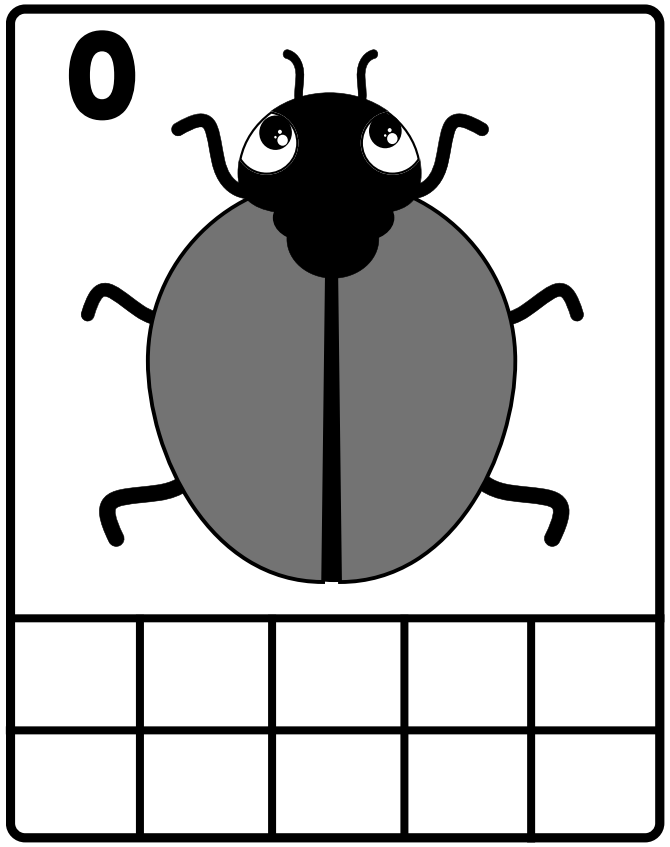

Siga-nos para adquirir outros materiais:

Site

https://matematicamonteiro.com/apoio-a-ed-domiciliar/

Instagram

https://www.instagram.com/matematicamonteiro/

WhatsApp - Grupo

https://chat.whatsapp.com/Ev4cOD0bOds5fvCVDhK4SV